25.06.20 CI
M:N

Name the 2D Shape

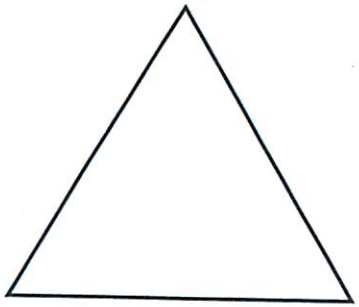

Number of sides _____

Name _____

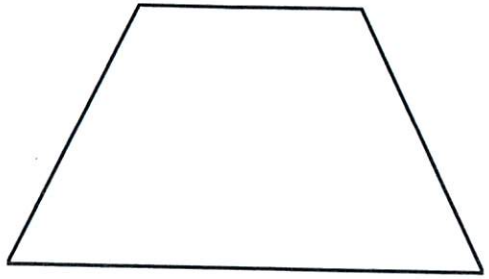

Number of sides _____

Name _____

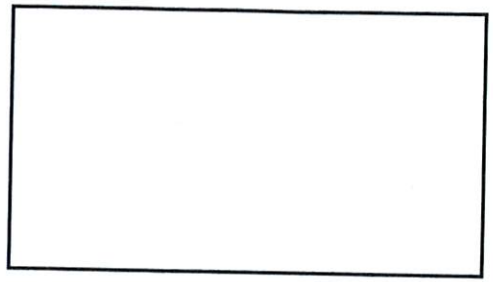

Number of sides _____

Name _____

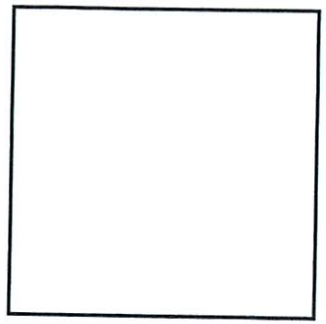

Number of sides _____

Name _____

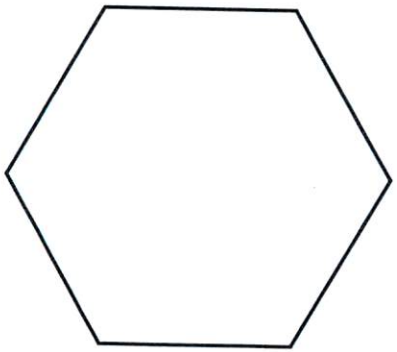

Number of sides _____

Name _____

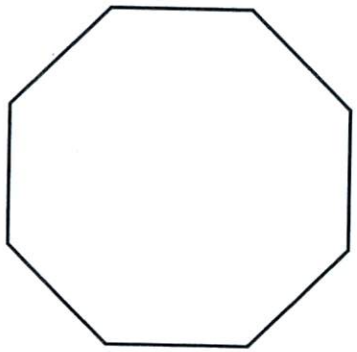

Number of sides _____

Name _____

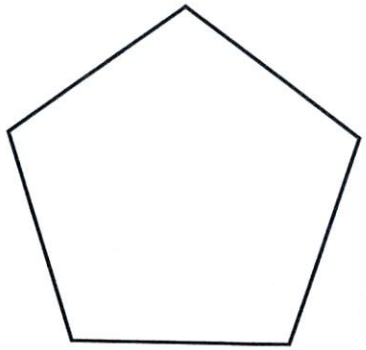

Number of sides _____

Name _____

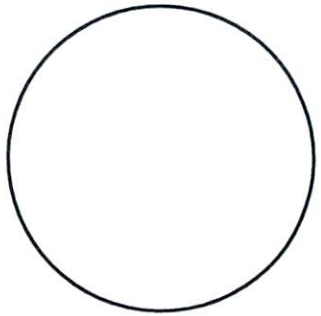

Number of sides _____

Name _____

twinkl

visit twinkl.com

twinkl Quality Standard Approved